RAMANUJAN GLOBAL SCHOOL, MANESAR

Winter Holiday homework

Class- 4th

Dear student,

Holidays are integral parts of a student's life. It is a time to explore and a time to learn in different ways. When holidays are given a meaningful direction, it results in a productive and enjoyable time. Let's use these holidays to pursue some hobbies and apply our minds creatively to learn new things and to bring a change in the environment, in our individual way.

GENERAL INSTRUCTIONS TO BE FOLLOWED WHILE DOING HOMEWORK:

1. Take a printout of the holiday homework worksheet.
2. Homework will be assessed for the neat handwriting, presentation, creativity and submission of the work on time.
3. Parents can be facilitator at home. However, the work should be done independently by the child in his/her handwriting.

English

a) Read Ch-10.
b) Learn word meaning and Q/A of chapter -7, 8 and Poem (The Rum Tum Tugger).
c) Write and learn page no.- 71 (1 to 10) Synonyms in NB. (English Gr.)
d) Write and learn page no.- 72 (1 to 10) Antonyms in NB. (English Gr.)
e) Write and learn page no.-73 (1 to 10) Homophones in NB. (English Gr.)
f) Learn an application to the principal for fee concession and essay on Mahatma Gandhi, Rainy season.

Hindi

क) पाठ-14 पढ़ें व शब्दार्थ कॉपी में लिखे व याद करे।
ख) पाठ -12 और13 के प्रश्नोत्तर याद करे।
ग) पाठ -13,14 और 15 का दोहराव करे।(हिंदी व्याकरण)
घ) पेज न.-65 में दिए गए पत्र कॉपी में लिखे व याद करे। (हिंदी व्याकरण)
ङ) महात्मा गांधी और गणतंत्र दिवस शीर्षक पर निबंध याद करे । (हिंदी व्याकरण)

Mathematics

a) Do practice of unit -15 to 17 in rough notebook.
b) Learn tables 2 to 20.
c) Draw types of polygons and name them on A-4 size sheet.
d) Do practice of some addition, subtraction, multiplication & division in rough notebook.

E.V.S.

a) Read Ch-18 and write part-A in notebook.
b) Learn book exercise and Q/A of Ch-15, 16 and 17.
c) Draw water cycle in A4 sheet.

G.K

a) Learn ch-31 to 37.
b) Do page no.- 63, 64 and Model paper-1 and 2.

Computer

a) Read Ch- 8 and learn book exercise, Q/A of Ch-6, 7.

Activity

a) Make a beautiful New Year card.
b) Make a wall hanging from waste materials.

NOTE-: Winter break will start from 31st December 2024 to 15th January 2025 from classes Pre-Nursery to 7th.
School will reopen on Thursday,16th January 2025 as usual time. During winter vacation, the school reception will open from 8:30 a.m to 1:30 p.m so, kindly submit the fee for the month of January.

संज्ञा

- निम्नलिखित संज्ञा शब्दों को छाँटकर उचित स्थान पर लिखिए–

लालकिला, सचिन, रमन, अच्छाई, फूल, मोहन, गर्व, फल, कुतुबमीनार, निराशा, कंप्यूटर, सेलफ़ोन, सफलता, कुर्सी, कल्पना, मिठास, नदी, कार, मुंबई, शाहरुख, लड़ाई, अमेरिका, अनीता, हरिद्वार

व्यक्ति	वस्तु	स्थान	भाव
सचिन	फूल	लालकिला	अच्छाई
_____	_____	_____	_____
_____	_____	_____	_____
_____	_____	_____	_____
_____	_____	_____	_____
_____	_____	_____	_____

प्रत्येक के दो-दो संज्ञा शब्द लिखिए-

1. मिठाइयों के नाम _____ _____
2. दिनों के नाम _____ _____
3. खेलने की वस्तुएँ _____ _____
4. खाने की वस्तुएँ _____ _____
5. पहनने की वस्तुएँ _____ _____
6. देशों के नाम _____ _____

विलोम शब्द और चित्र मिलान गतिविधि

नीचे दिए गए विलोम शब्दों और चित्रों का मिलान करें।

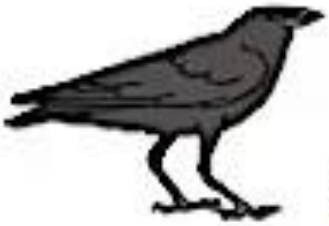

काला

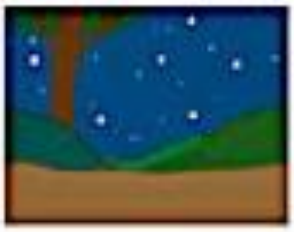

रात

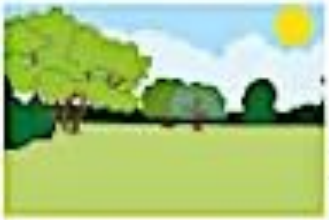

दिन

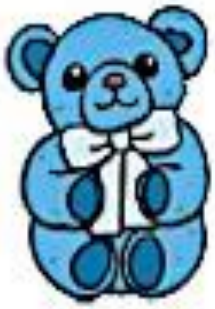

नरम

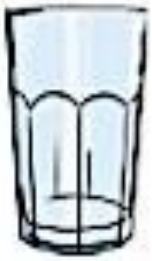

भरा

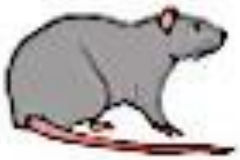

छोटा

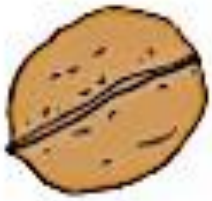

सख्त

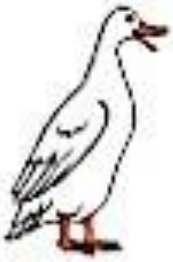

सफेद

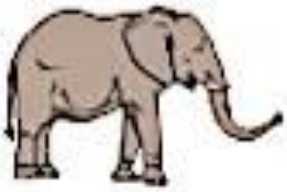

बड़ा

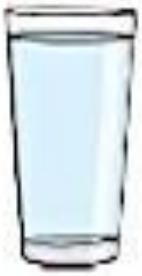

भरा

पर्यायवाची शब्द

- शब्द-समूह की सहायता से नीचे दिए गए शब्दों के दो-दो पर्यायवाची शब्द लिखिए-

सुबह : _____ _____

उपवन : _____ _____

निशा : _____ _____

तन : _____ _____

पुराना : _____ _____

सखा : _____ _____

प्राचीन

रात्रि पुरातन मित्र

वाटिका देह बगीचा

सवेरा काया प्रातः

दोस्त रात

- नीचे दी गई पहेलियों का मिलान उनके उत्तर वाले चित्रों से कीजिए। चित्र के दो नाम भी लिखिए–

पहेली	चित्र	नाम
रात में नभ पर आ जाता हूँ, मैं शीतलता फैलाता हूँ।	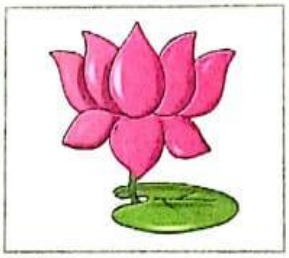	_____ _____
कीचड़ में मैं खिलता हूँ, सबसे सुंदर दिखता हूँ।	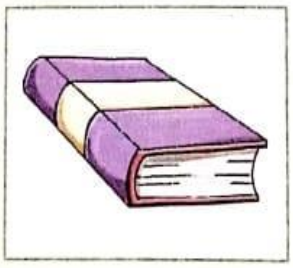	_____ _____
सच्चा साथी मैं कहलाऊँ, तुमको कितना ज्ञान दिलाऊँ।	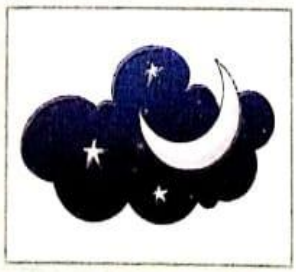	_____ _____

उपयुक्त शब्द भरकर अनुच्छेद पूरा कीजिए

तिरंगा झंडा

हरा	चक्र	सम्मान	तिरंगा	चौबीस
केसरिया	संदेश	राष्ट्रीय	खुशहाली	शान
सफेद	शांति	तीन	वीरता	प्रगति

हमारे देश के झंडे का नाम _____ है। यह हमारा_____ झंडा है। इसमें_____ रंग हैं। सबसे ऊपर_____ रंग है, बीच में _____ और सबसे नीचे_____ है। झंडे का केसरिया रंग_____ का है। तिरंगे का सफेद रंग_____ का_____ देता है । इसका हरा रंग हमारी_____ और समृद्धि को दर्शाता है। सफ़ेद रंग के बीच में एक _____ है |इसमें_____ तीलियाँ हैं। यह हमें _____ करने का संदेश देता है| तिरंगा झंडा हमारे देश की_____ है। हमें अपने झंडे का_____ करना चाहिए ।

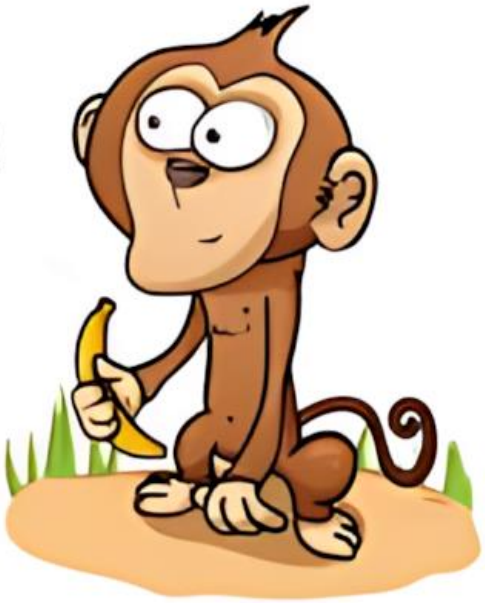

Monkeys love to play around. Monkeys live on trees. They have a long tail. They love to eat bananas. A group of monkeys is called troop.

1. **Where do the monkeys live?**

   a) trees b) den c) kennel

2. **What does monkeys like to eat?**

   a) fish b) banana c) orange

3. **What is a group of monkey called?**

   a) bunch b) pride c) troop

4. **Monkeys have a long _____.**

   a) Nose b) tail c) arm

https://whatisthourl.com

Match the Antonyms

awake		open
close		together
front		asleep
alone		back
happy		found
cold		big
little		sad
lost		hot

Interjections

- Choose and write the correct interjection to match each picture.

Yippee! This is great fun.	Oh no! It's starting to rain.
Hurray, we won!	Mmm, that cake was delicious!
Ouch!	Cheerio! It's time to leave.

1.

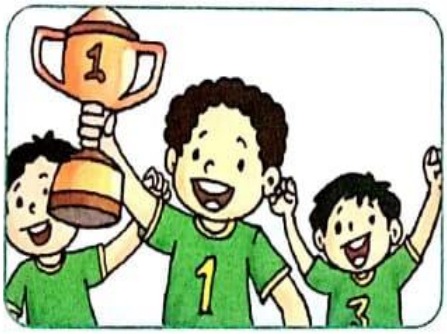

_____

2.

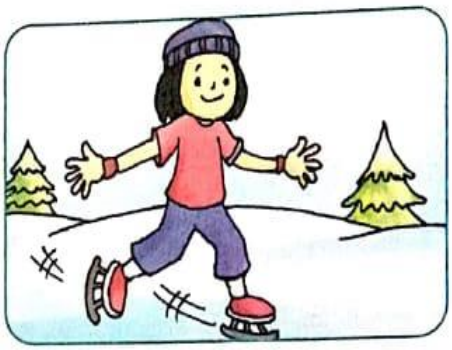

_____

3.

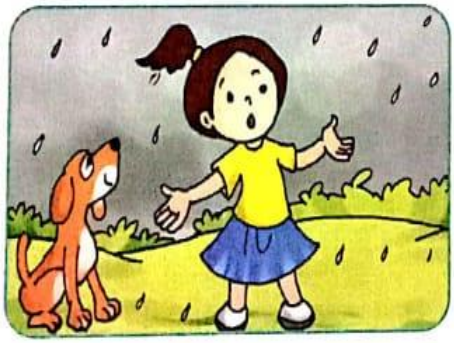

_____

4.

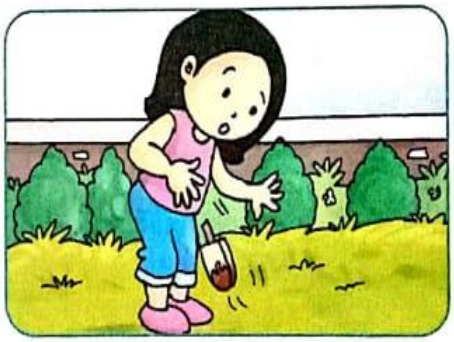

_____

5.

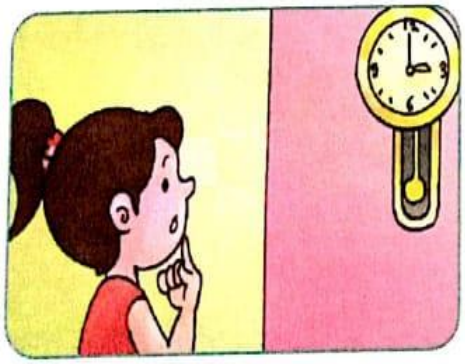

_____

6.

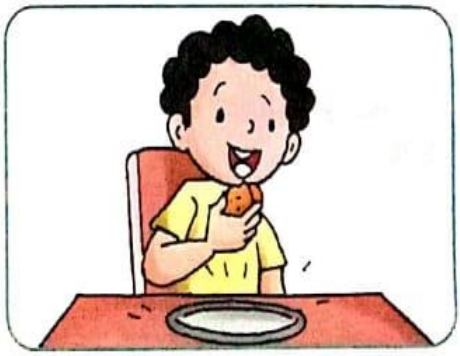

_____

Fill in the blanks with the prepositions given in the box :

in, on, under, over, behind, beside, between, in front of

1. The cat is _____ the bench. 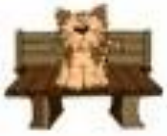

2. The ball is _____ the bat. 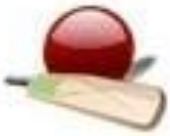

3. The boy is _____ the car. 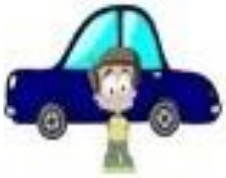

4. The books are _____ the box. 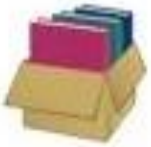

5. The shoes are _____ the table. 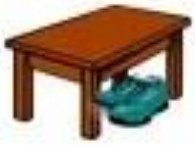

6. The girl is _____ the book. 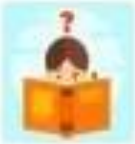

7. My dog jumped _____ the box. 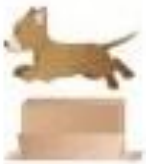

8. The ball is _____ the boxes. 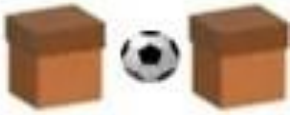

Water Puzzle

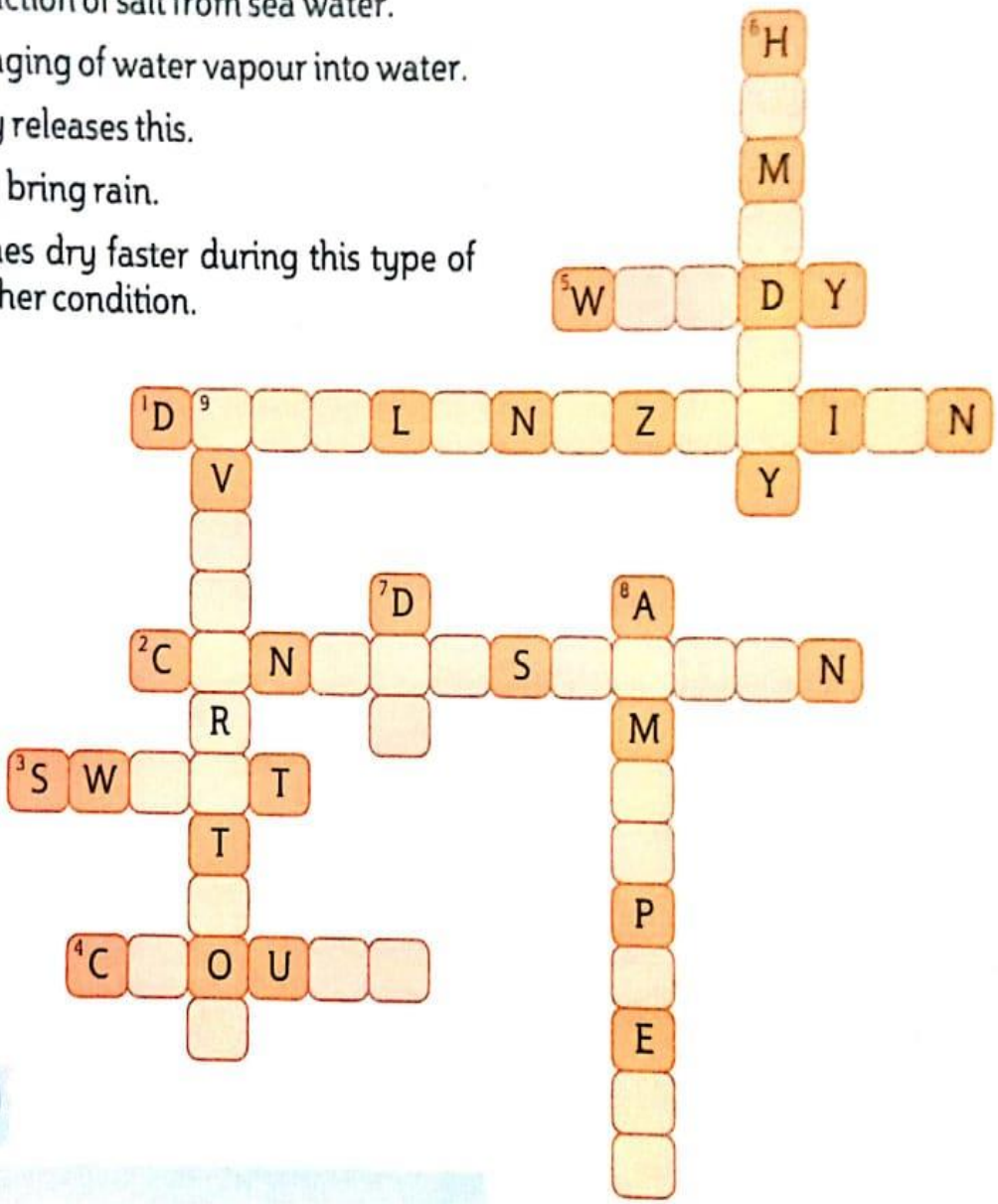

- Solve the crossword puzzle using the clues.

Across

1. Extraction of salt from sea water.
2. Changing of water vapour into water.
3. Body releases this.
4. They bring rain.
5. Clothes dry faster during this type of weather condition.

Down

6. Amount of water vapour in the air.
7. Tiny drops of water on leaves.
8. Blanket of air.
9. Changing of water into vapour.

Clean Surroundings

- Read the following list of instructions and draw a smiley against those that help in keeping our environment clean and healthy.

1. We must sweep and mop our house once a month. ☐
2. We must dust and clean our shelves and cupboards regularly. ☐
3. We must wipe our table after every meal. ☐
4. We must throw food particles on the floor and not in the dustbin. ☐
5. We must clean the spider-webs off our ceilings regularly. ☐
6. Food particles on the ground attract household pests like cockroaches, etc. ☐
7. All the drains should be kept uncovered. ☐
8. Food kept in the open and uncovered is very good for us. ☐

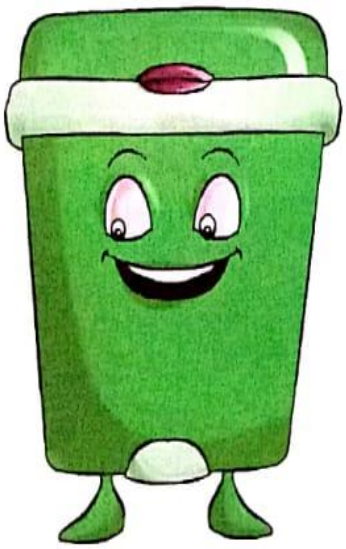

- Draw a line and take the following wastes to the right garbage bin.

Wet garbage bin

Old newspaper

Empty glass bottles

Left-over food

Vegetable peels

Old and broken wires

Polythene bags

Broken iron handle

Broken plastic toys

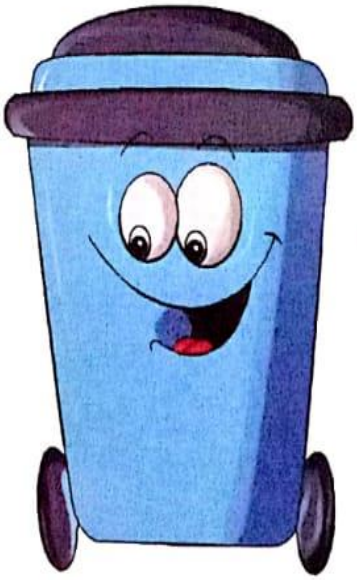

Dry garbage bin

Sports Symbols

- Sports symbols are used to represent a game. Here are some sports symbols. Identify the sports they represent and write under them.

1.

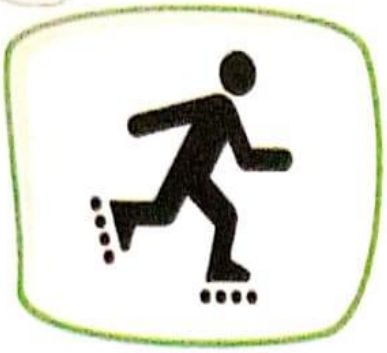

2.

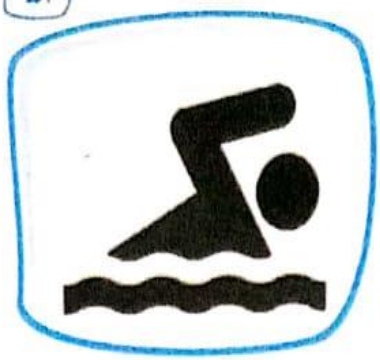

3.

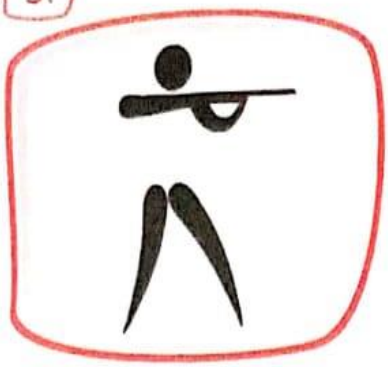

4.

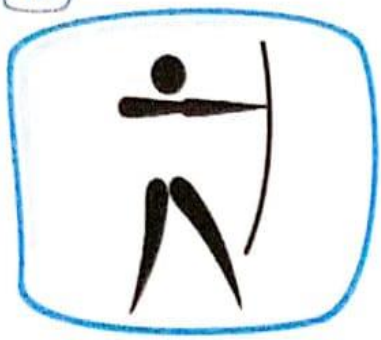

5.

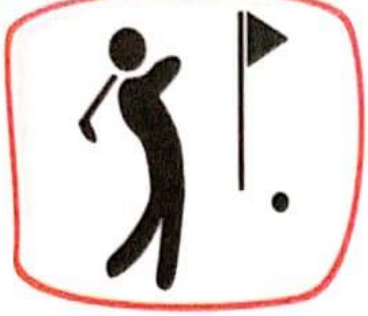

6.

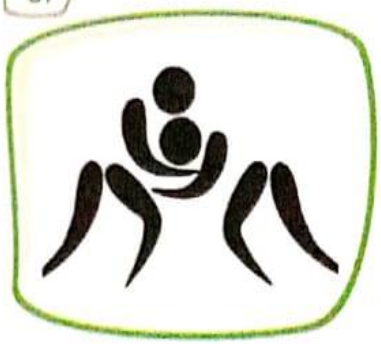

7.

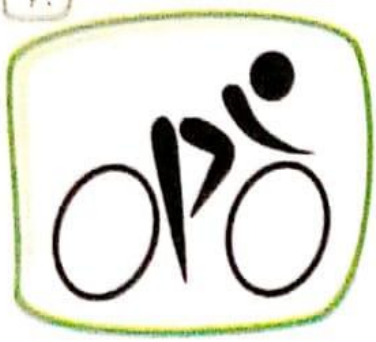

8.

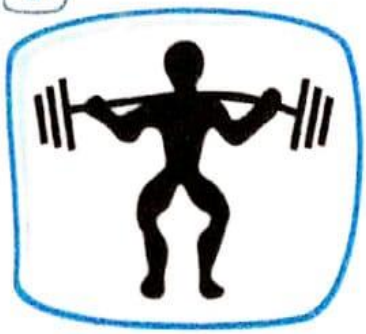

9.

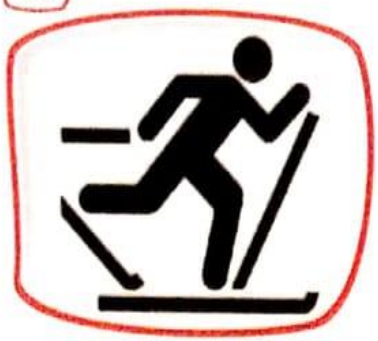

Match the following

Copy	Ctrl + X
Paste	Ctrl + Y
Cut	Ctrl + Z
Undo	Ctrl + C
Redo	Ctrl + P
Save	Ctrl + V
Open	Ctrl + S
Print	Ctrl + O

Telling time Worksheet

Write the time.

1 a. 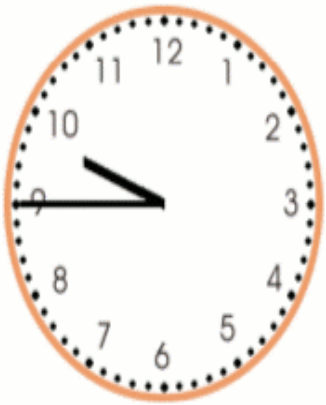 _____ : _____	**1 b.** 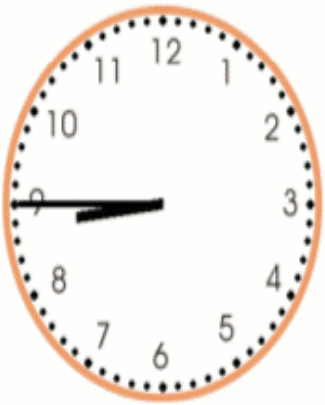 _____ : _____
2 a. 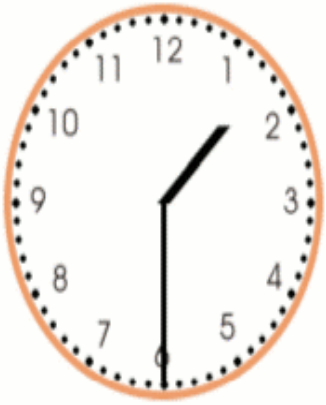 _____ : _____	**2 b.** 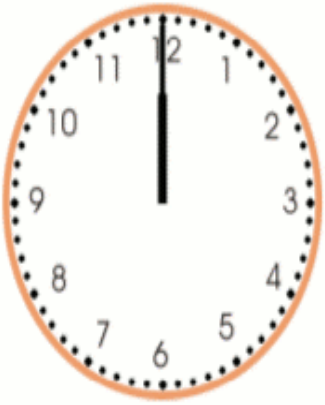 _____ : _____
3 a. 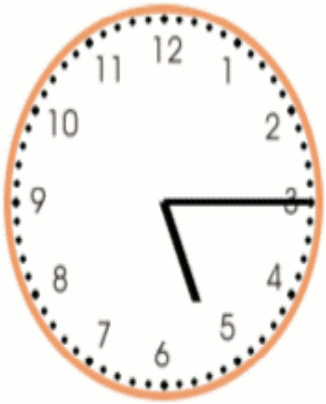 _____ : _____	**3 b.** 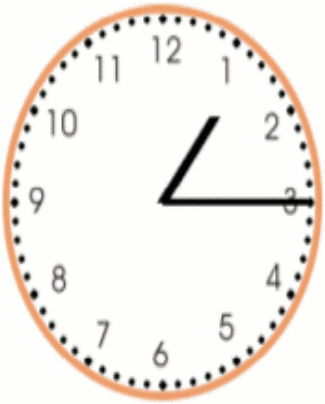 _____ : _____

Name: _____

Fractions

What fraction of each shape is shaded?
Write the missing numerator or denominator for each.

a. 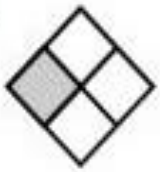 $\frac{1}{\_\_}$

b. 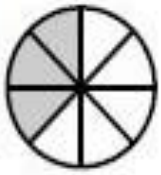 $\frac{\_\_}{8}$

c. 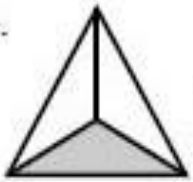 $\frac{1}{\_\_}$

d. 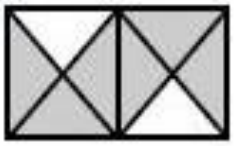 $\frac{6}{\_\_}$

e. 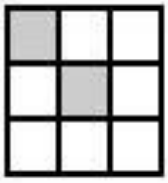 $\frac{2}{\_\_}$

f. 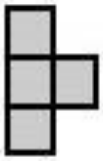 $\frac{\_\_}{4}$

g. 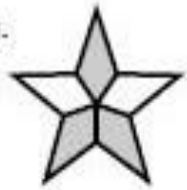 $\frac{\_\_}{5}$

h. 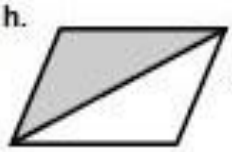 $\frac{\_\_}{2}$

i. 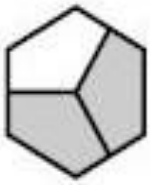 $\frac{2}{\_\_}$

j. 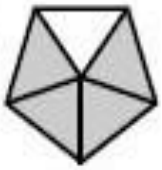 $\frac{4}{\_\_}$

k. 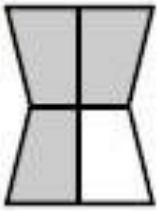 $\frac{\_\_}{4}$

l. 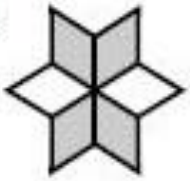 $\frac{4}{\_\_}$

m. 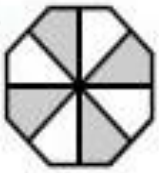 $\frac{4}{\_\_}$

n. 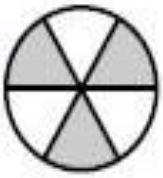 $\frac{\_\_}{6}$

o. 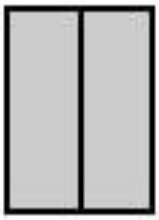 $\frac{\_\_}{2}$

Addition and Subtraction of Measurement

- Add the following quantities.

1.

kg	g
263	50
+ 63	153

2.

km	m
48	480
+19	168

3.

L	mL
75	300
+48	284

4.

m	cm	mm
15	48	6
+34	56	7

5.

kg	g	mg
374	25	81
+107	36	13

6.

kL	L	mL
35	606	248
+462	150	783

- Subtract the following quantities.

1.

m	cm
645	37
−246	18

2.

kg	g
48	360
−23	142

3.

L	mL
293	435
−153	256

4.

km	m
85	128
−36	142

5.

g	mg
456	190
−50	28

6.

kL	L
706	253
−172	312

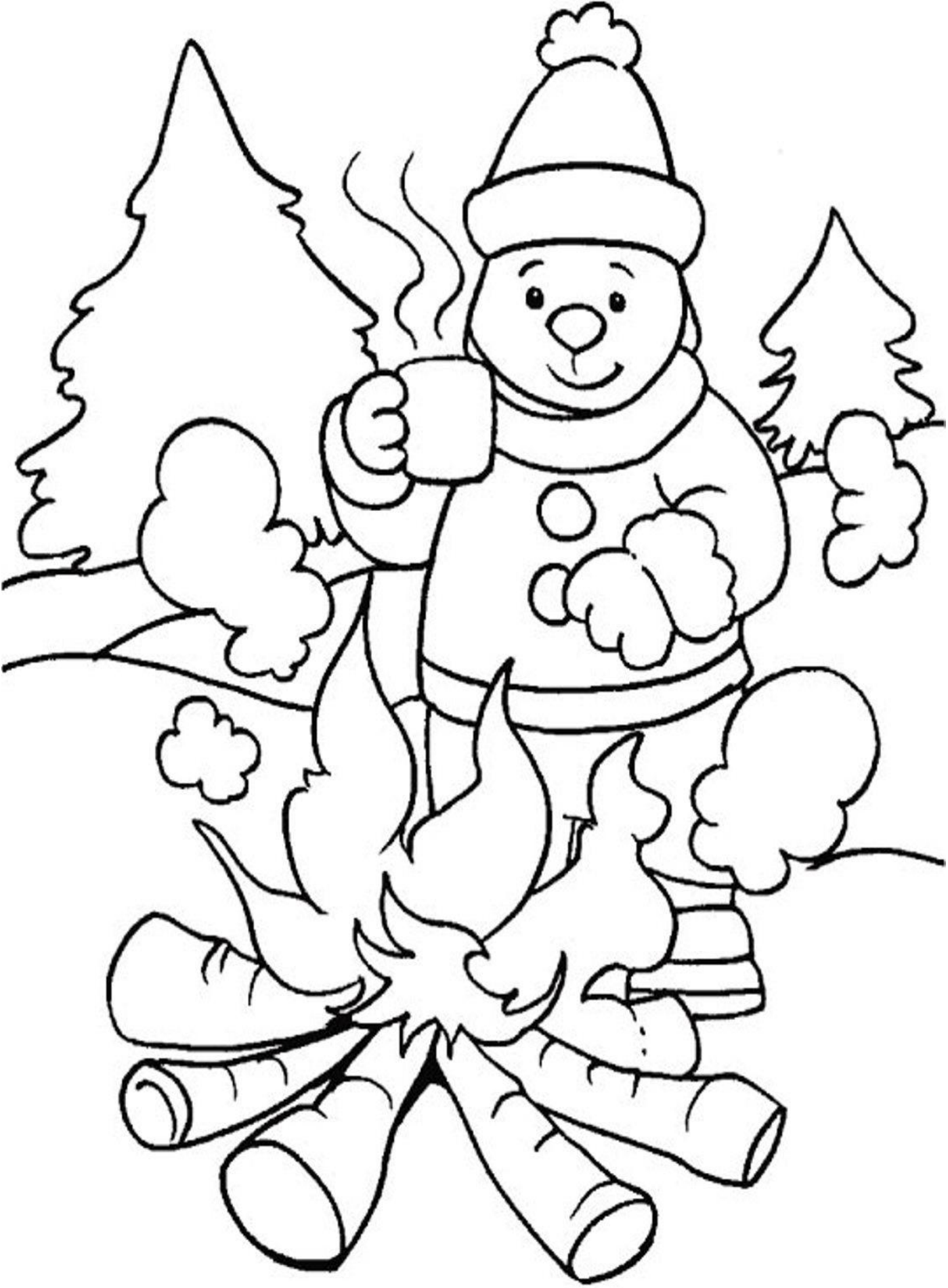

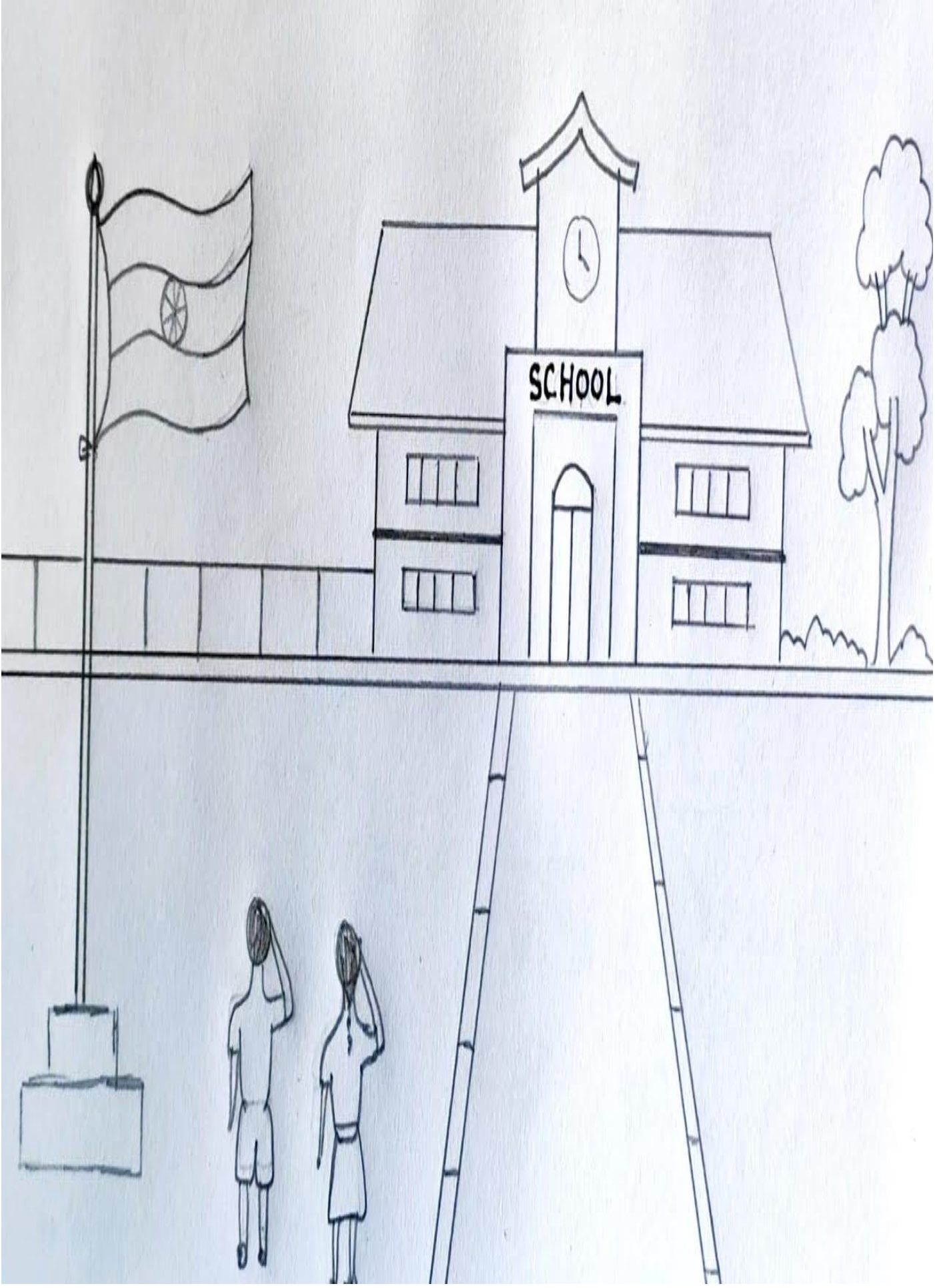
SCHOOL